Name_____ Date_____

Graph the Trig. Function w/s P

1) $y = \sec x$

2) $y = -2\sec x$

3) $y = \sec 2x$

4) $y = \sec\left(x - \frac{\pi}{6}\right)$

5) $y = \csc x$

6) $y = \csc x + 1$

7) $y = \csc\left(\frac{\pi}{4}x\right)$

8) $y = \csc\left(x + \frac{\pi}{4}\right)$