Name_____ Date_____

Graph the Trig. Function w/s O

1) $y = \tan x$

2) $y = \tan x - 2$

3) $y = \tan\left(\frac{x}{4}\right)$

4) $y = \tan\left(x + \frac{\pi}{3}\right)$

5) $y = \cot x$

6) $y = 2\cot x$

7) $y = \cot(\pi x)$

8) $y = \cot\left(x + \frac{\pi}{4}\right)$