Name_____ Block_____

Solve the Quadratic by graphing.

1)

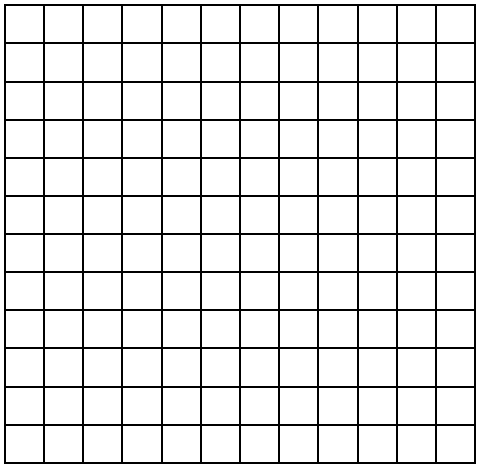

$x^2 - x = 2$

2)

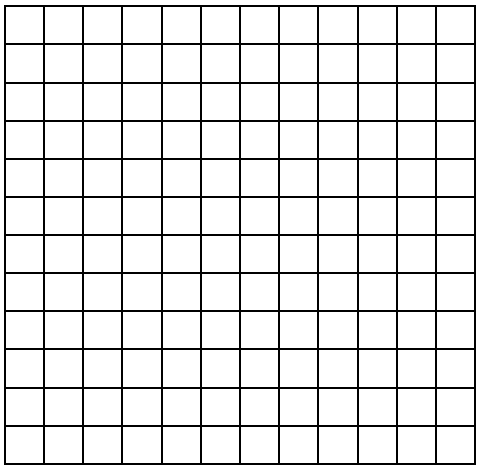

$x^2 + 4 = 5x$

3)

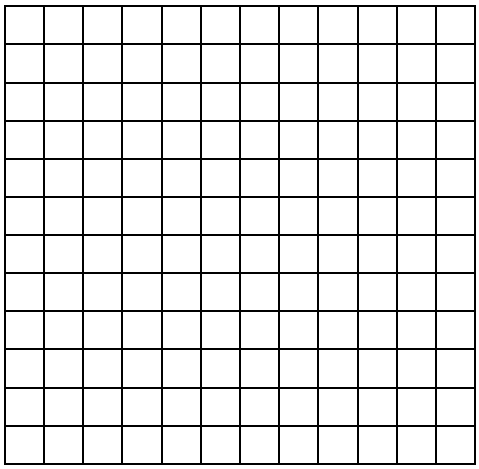

$-x^2 + x = -6$

4) $3x^2 + 6x + 3 = 0$

5) $-2x^2 + 2x + 4 = 0$

6) $x^2 + -3x - 4 = 0$