Name_____ Block_____

Solve the Quadratic by graphing.

1)

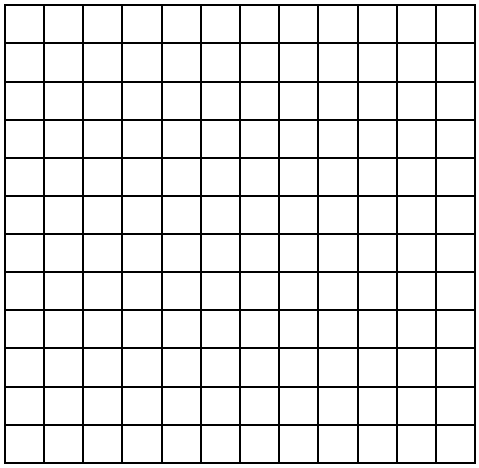

$x^2 + 2x = 3$

2)

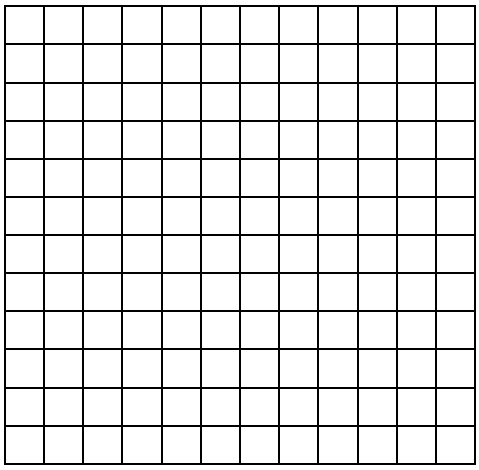

$x^2 + 4 = 4x$

3)

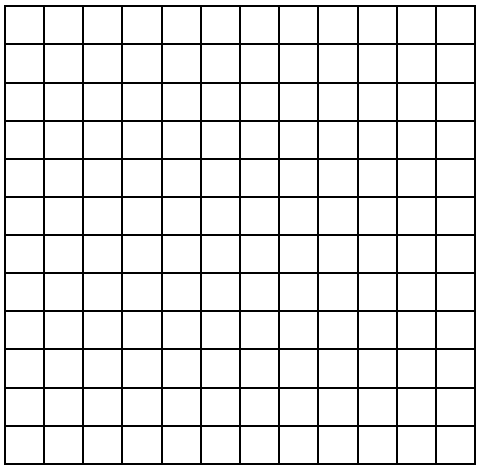

$-x^2 + 6x = 8$

4) $2x^2 + 8x + 6 = 0$

5) $-x^2 + x + 6 = 0$

6) $x^2 + 6x - 7 = 0$