Name_____ Date_____

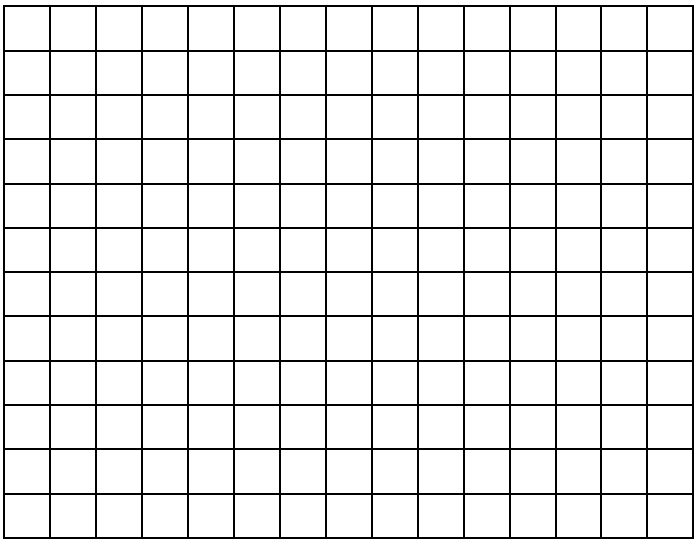

Graph the Logarithmic Function

1)

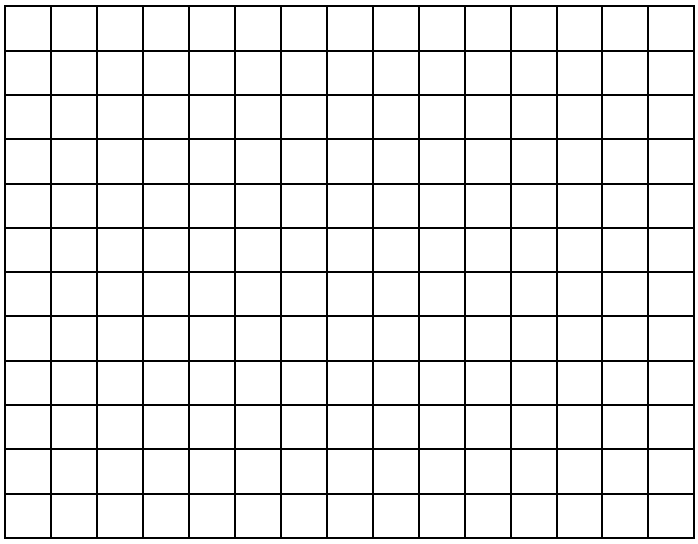

$f(x) = \ln x$

2)

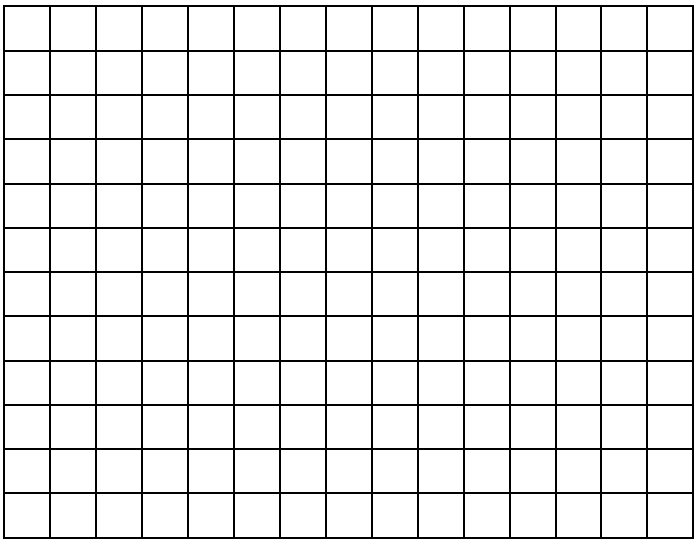

$f(x) = \ln x - 2$

3)

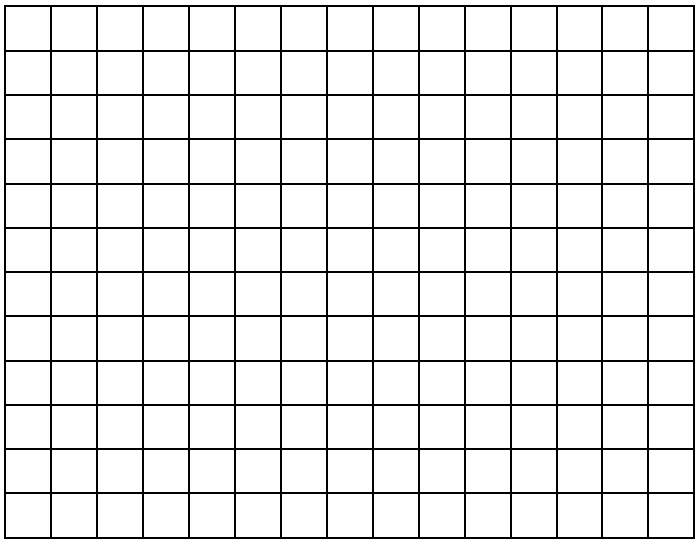

$f(x) = \ln(x+3)$

4) $f(x) = -\ln(x-2)$

5) $f(x) = \log_2 x$

6) $f(x) = \log_2 x - 3$

7) $f(x) = \log_2 (x+1)$

8) $f(x) = -3\log_2 x + 2$