Name_____ Date_____

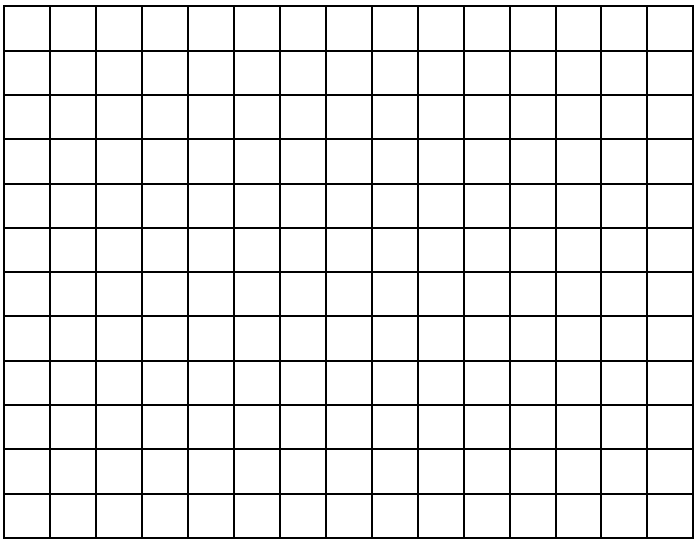

Graph the Exponential Function. A

1)

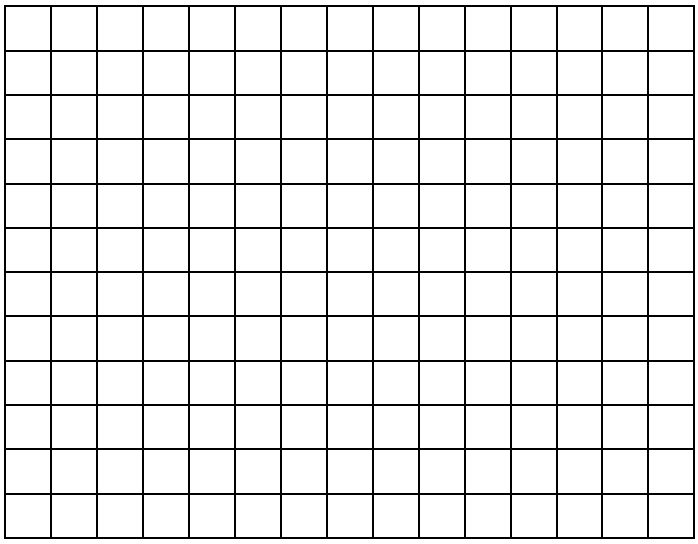

$f(x) = e^{x}$

2)

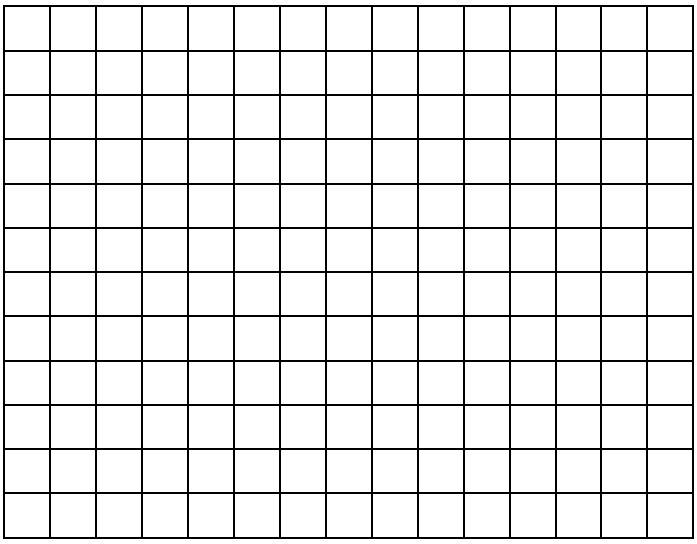

$f(x) = e^{x} - 3$

3)

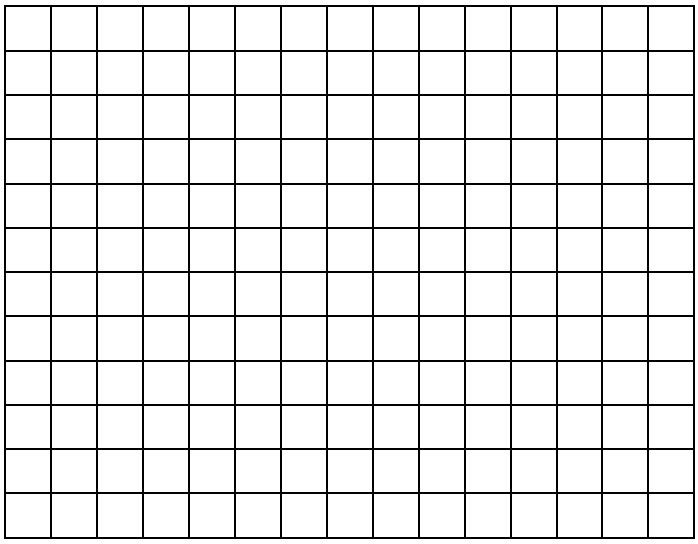

$f(x) = e^{(x+2)}$

4) $f(x) = -2e^{(x-1)}$

5) $f\left(x\right)=2^{x}$

6) $f\left(x\right)=2^{x}+1$

7) $f\left(x\right)=2^{\left(x-3\right)}$

8) $f\left(x\right)=-3\bullet 2^{\left(x+1\right)}$