Name_____Block_____

1) $y = 3x - 2$

2) $y = \frac{1}{2}x + 1$

3) $y = -2x + 3$

4) $y = -\frac{3}{4}x$

5) $x = -1$

6) $y = \frac{5}{2}$

7) $3x + 4y = 12$

8) $-5x + 4y = 20$

9) $y = 5x$

10) $2x = -6$

11) $3x + 6y = -3$

12) $y = \frac{5}{3}x$