Name_____ Block_____

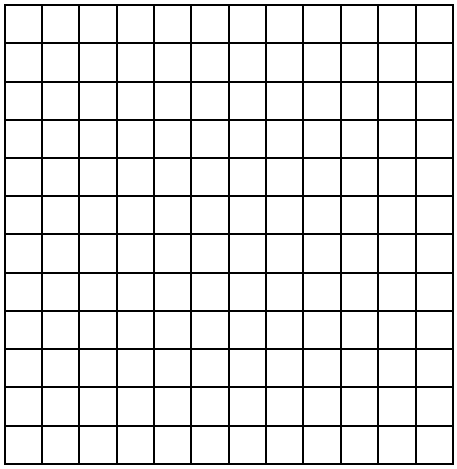

1)

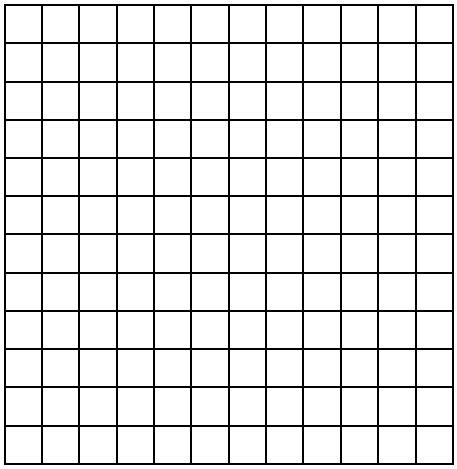

$x < 4$

2)

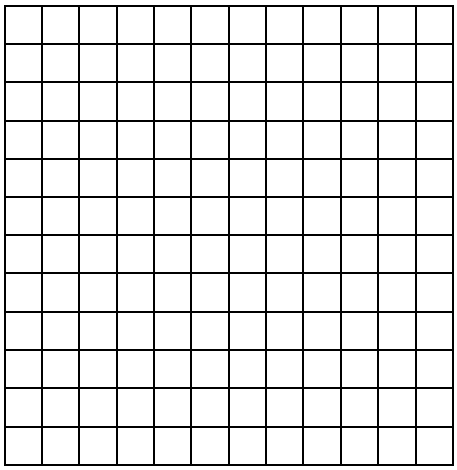

$y \geq -3$

3)

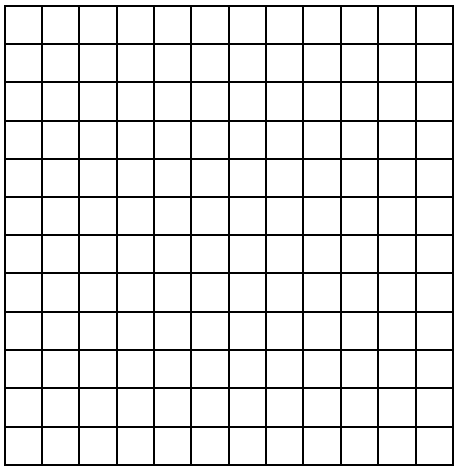

$x - y \geq 4$

4) $x < 4$
$y \geq -3$
$x - y \geq 4$

5) $y \geq x - 2$
$y < x + 1$

6) $x \geq 0$
$-x + 3y \leq 6$
$y > x$

7) $y < 3$
$y > 1$

8) $x \geq 1$
$x \leq 4$
$y \geq -1$
$y \leq \frac{1}{2}x + 1$