Name_____ Block_____

Make a table. Graph the line.

1) $y = -x + 3$

X	Y
-2	
0	
1	

2) $y = 3x - 4$

X	Y
0	
1	
3	

Use quick graph method to graph the line

3) $y = \frac{-2}{3}x - 1$

4) $y = 3$

5) $x + 3y = 6$

6) $y = -x + 2$

7) $2x = -8$

8) $y = x$

9) $y = 3x - 2$

10) $3x - 5y = 10$