Name_____ Block_____

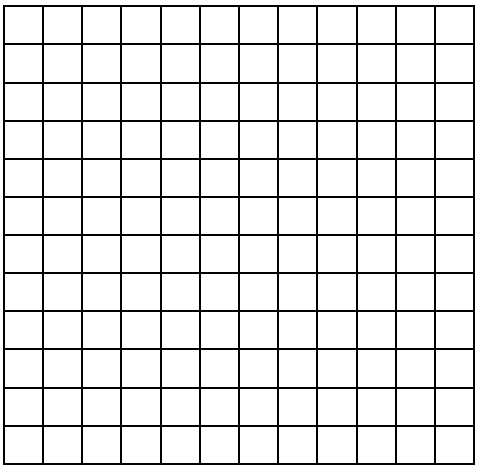

Graph the quadratic equation

1)

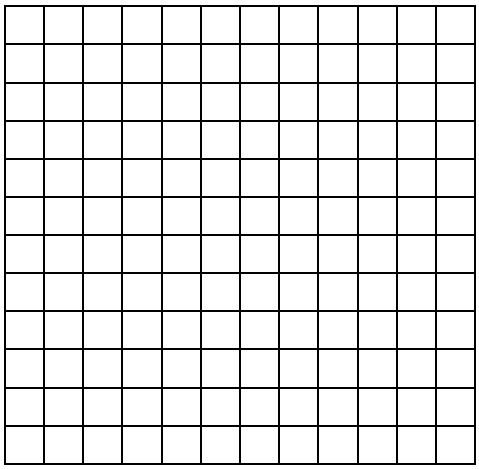

$y = -x^2 + 2$

2)

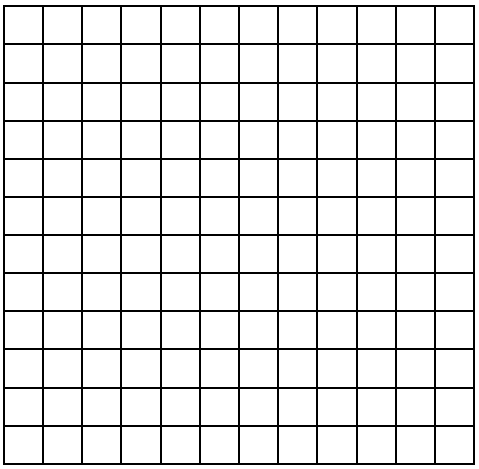

$y = x^2 - 2x$

3)

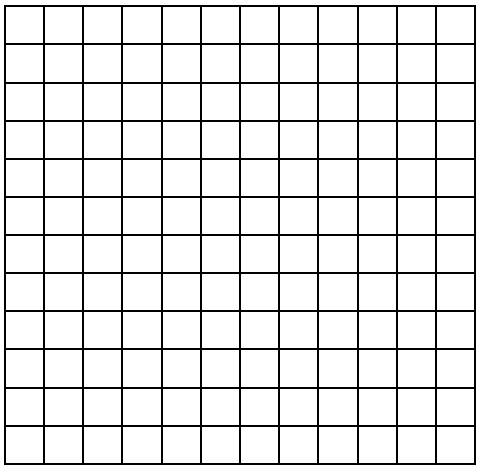

$y = x^2 - 7x + 6$

4) $y = x^2 + 4x + 4$

5) $y = -x^2 + 8x + 2$

6) $y = 2x^2 - 8x + 3$

7) $y = (x + 1)^2 + 3$

8) $y = -2(x + 2) - 3^2$