Name_____ Block_____

Vertex Form. Graph the Quadratic equation.

1)

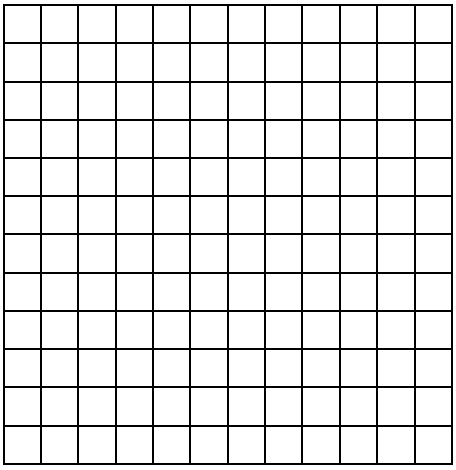

$y = (x+1)^2 + 3$

2)

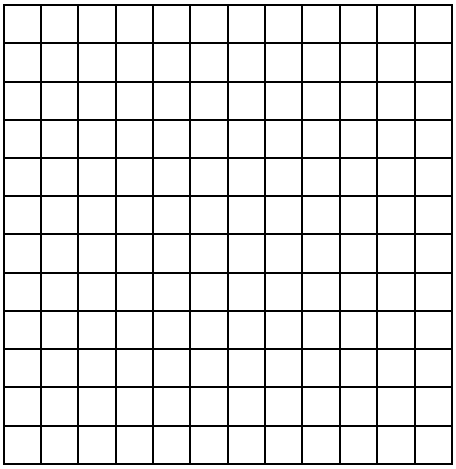

$y = (x-3)^2 + 2$

3)

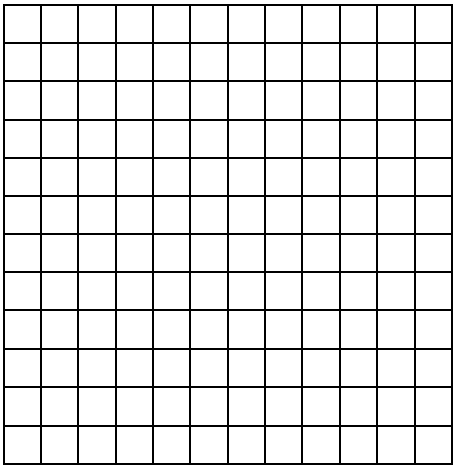

$y = (x-2)^2 - 5$

4)

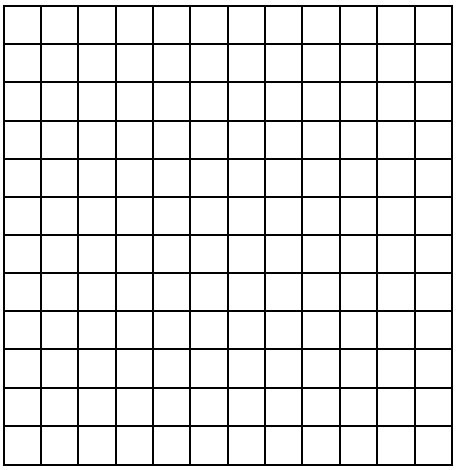

$y = -(x+2)^2 + 1$

5)

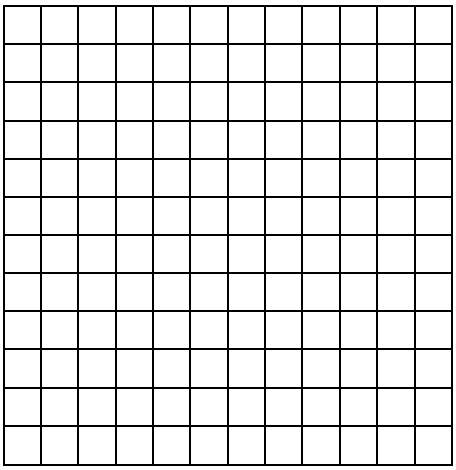

$y = -2(x+2)^2 - 3$

6)

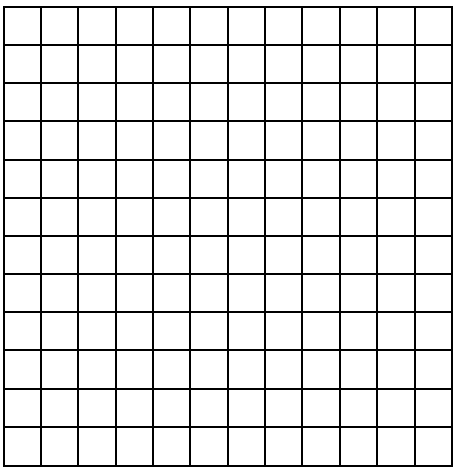

$y = -3(x-1)^2 - 4$

7)

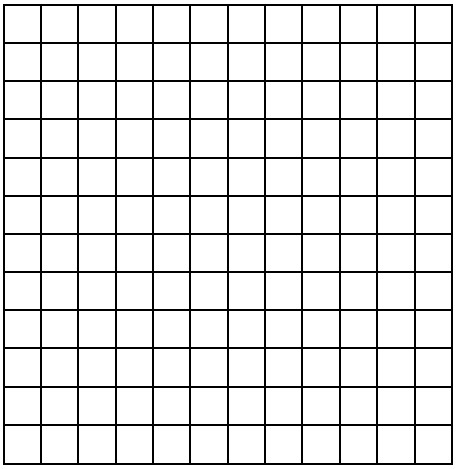

$y = \frac{1}{3}(x-3)^2 + 2$

8)

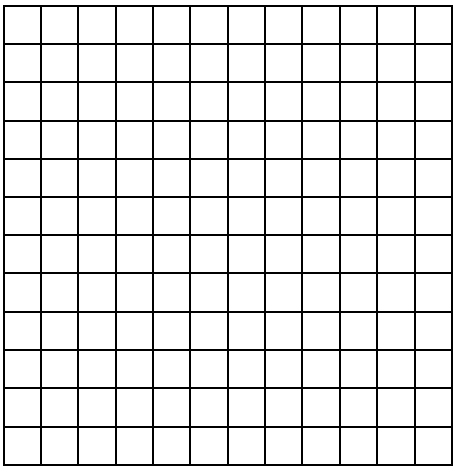

$y = -\frac{1}{2}(x+3)^2 + 2$