Name_____Date_____

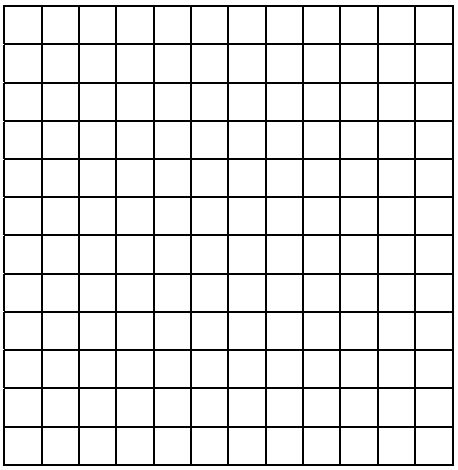

Graph. State the domain and range.

1)

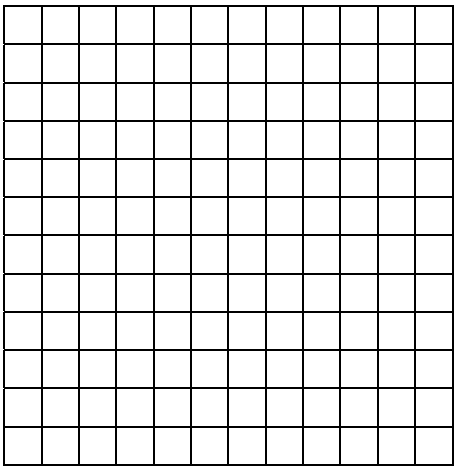

$f(x) = \log_2(x-4)$

2)

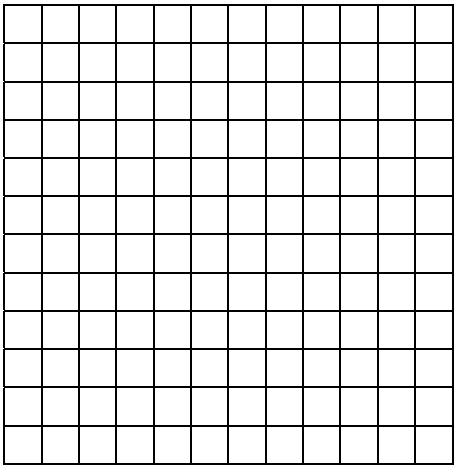

$f(x) = \ln x$

3)

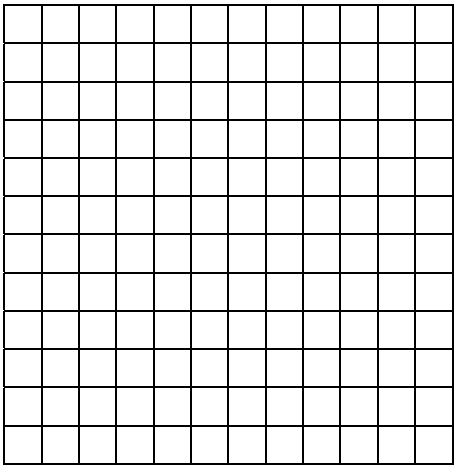

$f(x) = -3\ln x$

4)

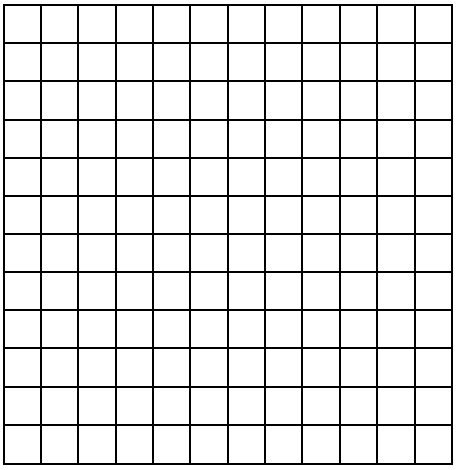

$f(x) = 2 + \log_3(x)$

5)

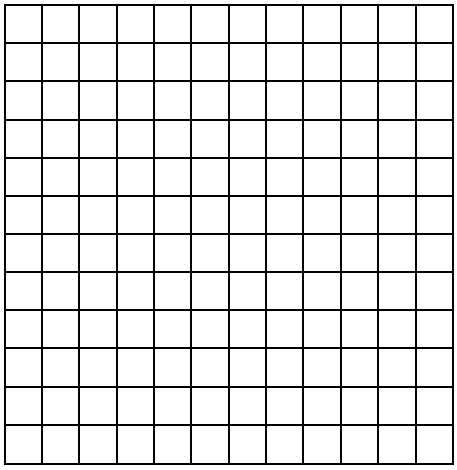

$f(x) = 1 + \ln(-x)$

6) $f(x) = \log_3(x-1) - 2$