Name_____ Block_____

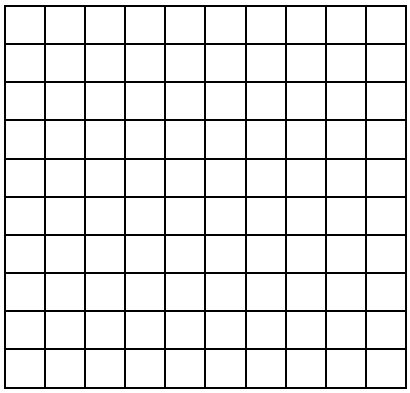

Graph the inequalities.

1)

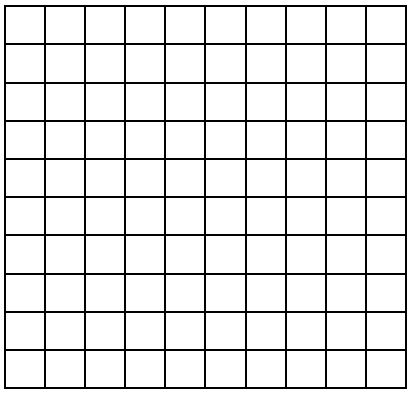

$x > \frac{1}{2}$

2)

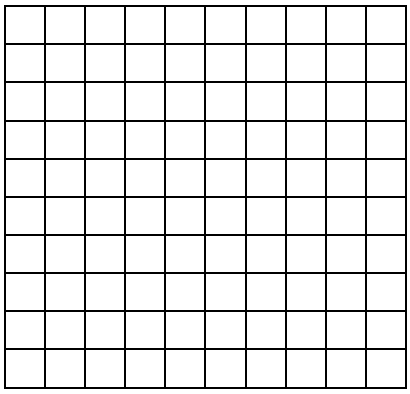

$y \le \frac{1}{2}x + 2$

3)

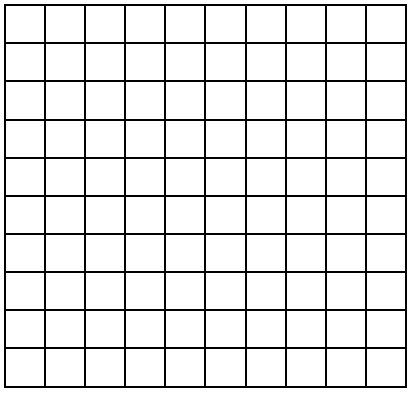

$y > 3x - 4$

4)

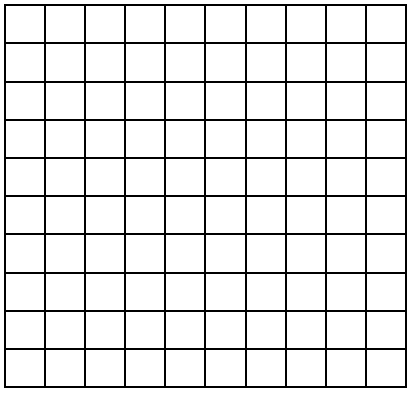

$y \ge 0$

5)

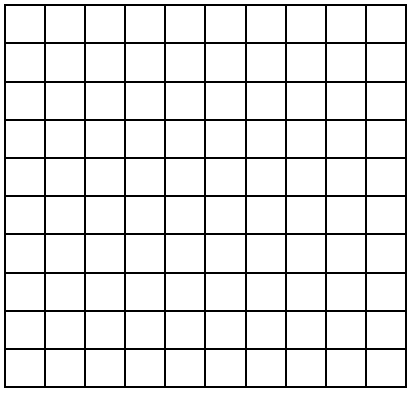

$y \le \frac{2}{3}x$

6) $3x < -6$

7) $3x - y > 6$

8) $2x + 4y \leq -12$

9) $3x + 5y \geq 10$

10) $x - 3y < 5$

11) $x < 0$

12) $3x - 2y \geq -9$