Name_____ Block_____

Graph the exponential and its inverse logarithm. w/s 4
Graph the asymptotes.

1) $y = 3^x$

2) $y = 1.5^x$

3) $y = \left(\frac{1}{2}\right)^x$

4) $y = 5^{-x}$