Name_____ Block_____

1) $y = |x| + 1$

2) $y = -2|x| + 3$

3) $y = |x - 2|$

4) $y = -3|x + 1|$

5) $y = 4|x|$

6) $y = -|x-3|$

7) $y = |x+2| - 3$

8) $y = -2|x-1| + 2$